PREFEITURA MUNICIPAL DE TAUBATÉ
SECRETARIA DE EDUCAÇÃO

ESCOLA SEM MUROS: EM CASA TAMBÉM SE APRENDE!

Matemática 1º ano

Atividades com a habilidade (EF01MA03) estimar e comparar quantidades de objetos de dois conjuntos (em torno de 20 elementos), por estimativa e/ou por correspondência (um a um, dois a dois) para indicar “tem mais”, “tem menos” ou “tem a mesma quantidade”.

1. CIRCULE O NUMERAL CORRESPONDENTE A QUANTIDADE DE ELEMENTOS DE CADA CONJUNTO.

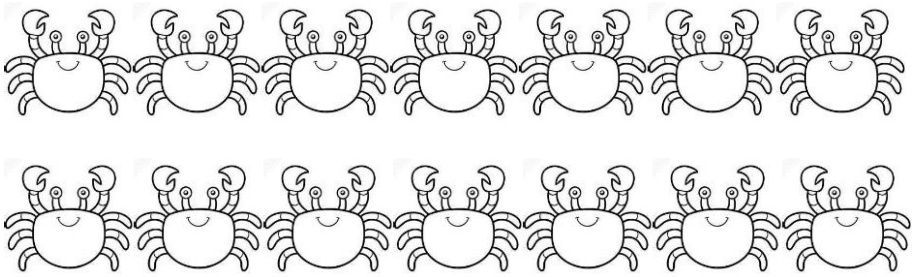

11 12 13 14 15 16 17 18 19 20

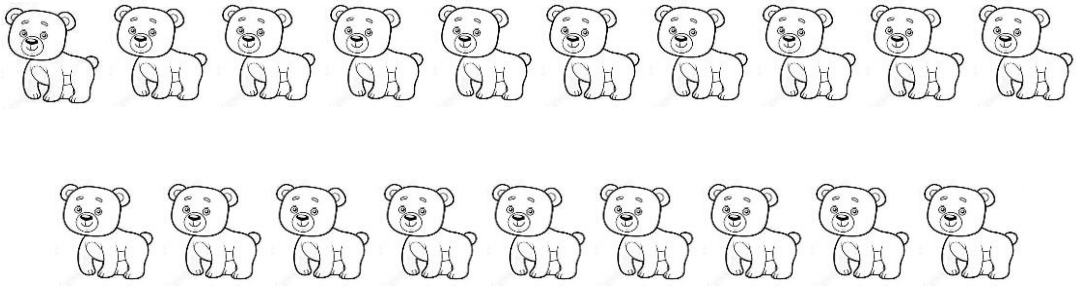

11 12 13 14 15 16 17 18 19 20

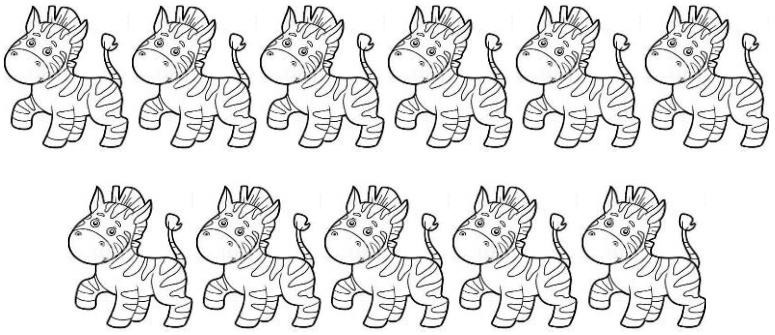

11 12 13 14 15 16 17 18 19 20

2.

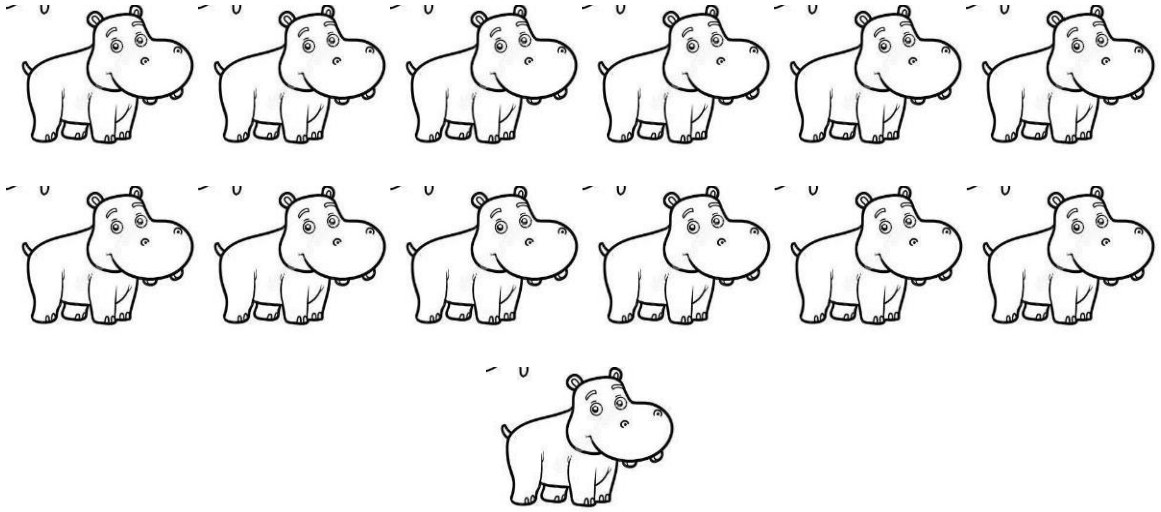

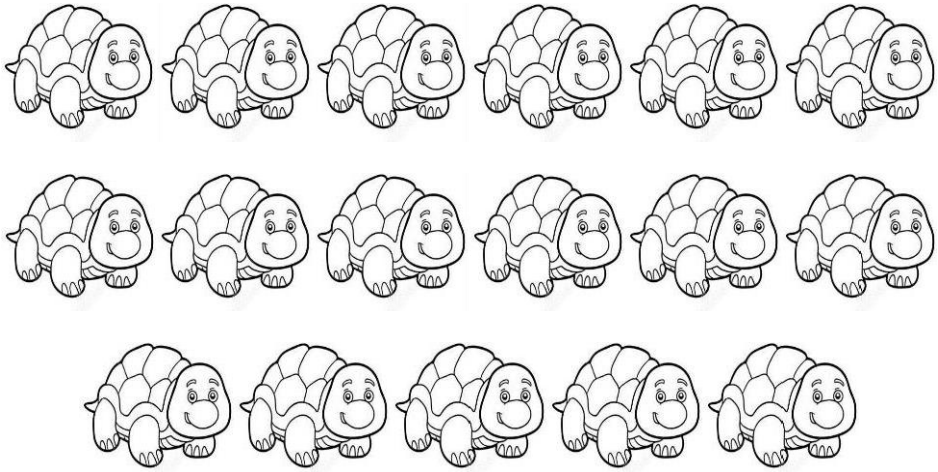

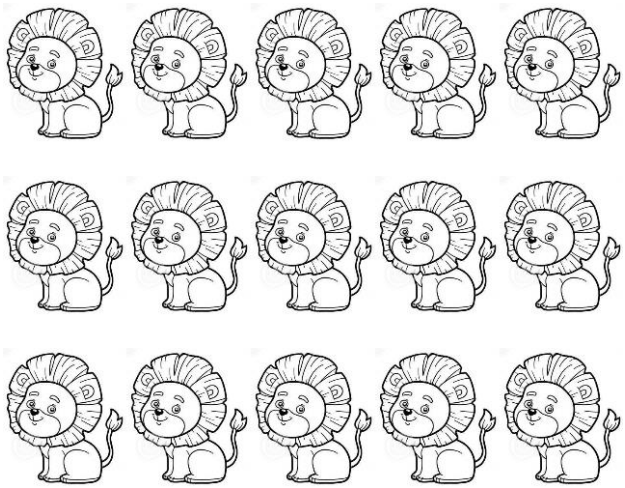

PINTE APENAS O CONJUNTO COM MENOS ANIMAIS

3. LIGUE CADA GRUPO DE ELEMENTOS AOS SEUS NÚMEROS CORRESPONDENTES:

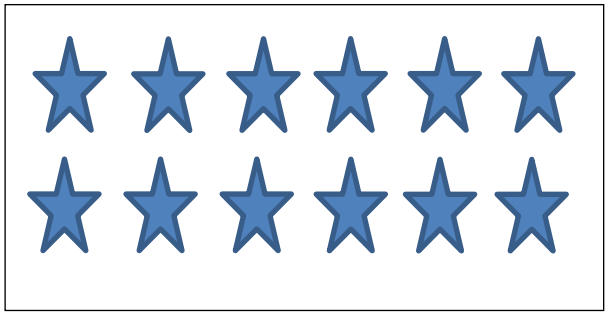

12

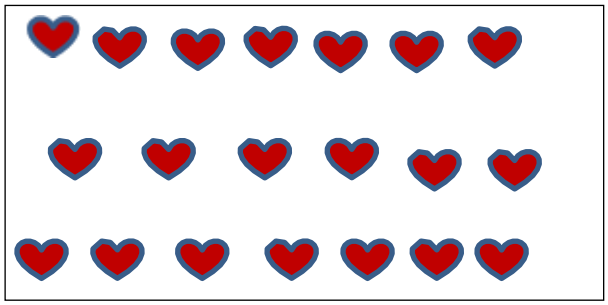

13

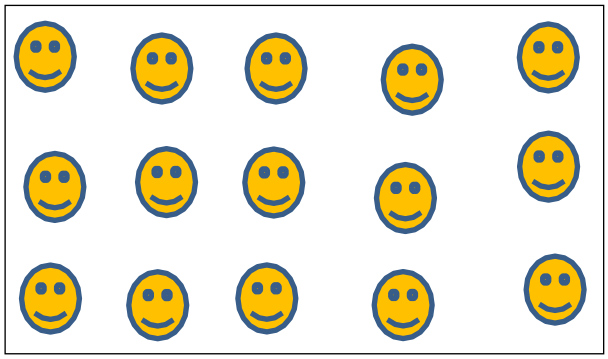

15

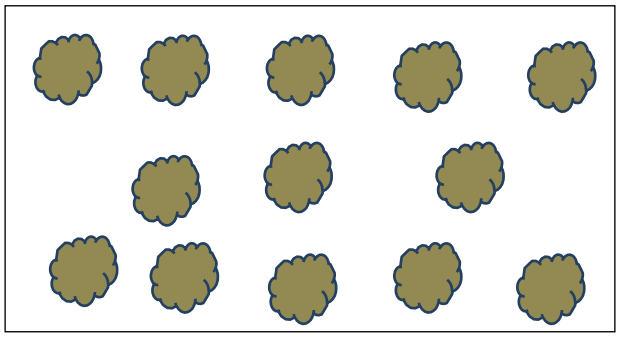

18

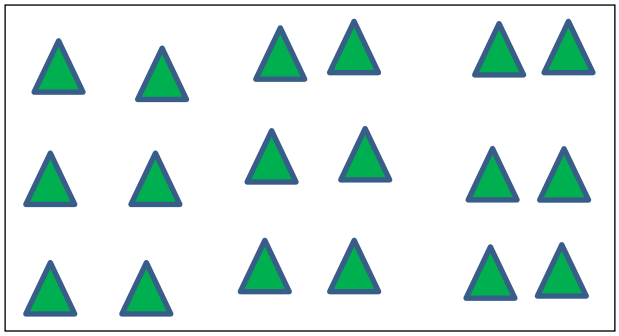

20

4.

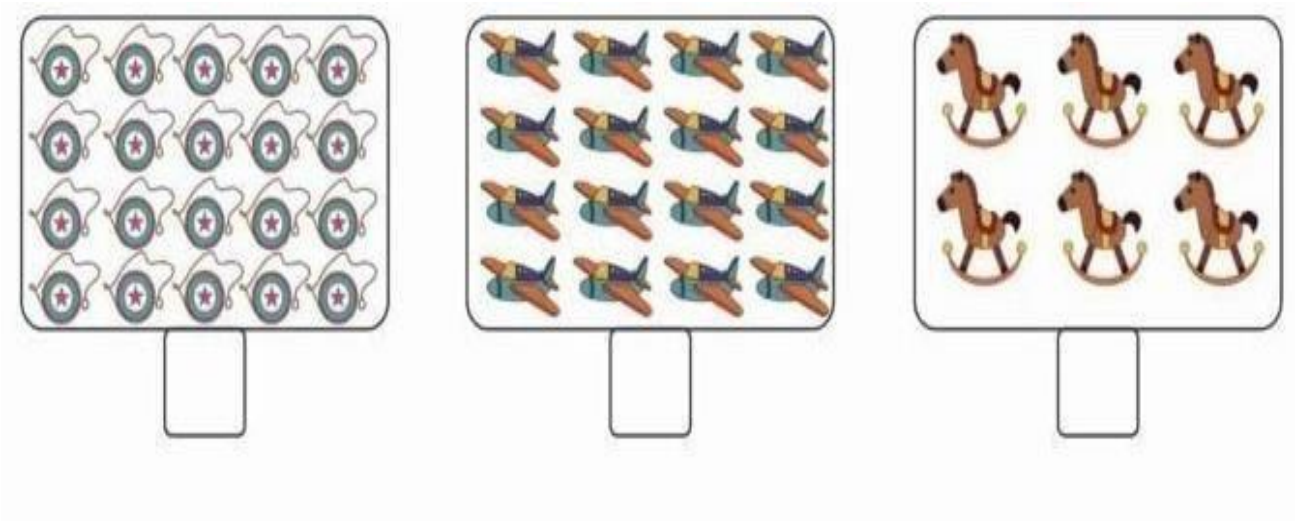

ESCREVA O ALGARISMO CORRESPONTENTE A QUANTIDADE DOS ELEMENTOS ABAIXO.

A) QUAL O GRUPO ACIMA TEM MAIS ELEMENTOS?

( ) IOIÔ

( ) AVIÕES

( ) CAVALINHOS

B) QUAL O GRUPO TEM MENOS ELEMENTOS?

( ) IOIÔ

( ) AVIÕES

( ) CAVALINHOS

5 - COMPLETE A SEQUÊNCIA NUMÉRICA.

1				5			8		
	12				16				20

Professoras parceiras para elaboração das atividades

Aline dos Santos Reis de Oliveira
Clélia Benedita do Prado
Fernanda Avagliano Lopes Prado
Maria Elizia Alves de Araújo
Maria Inês Martins Rosa